Pracovní listy pro 2. třídu

maminkám.cz

A. Kolik kostiček je vybarvených?

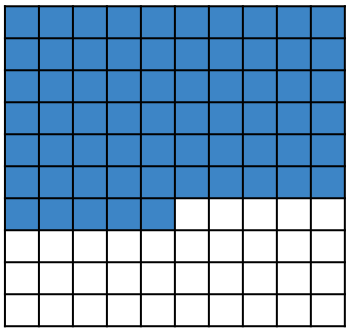

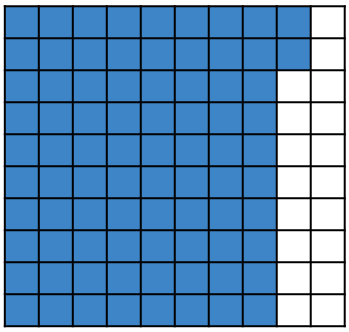

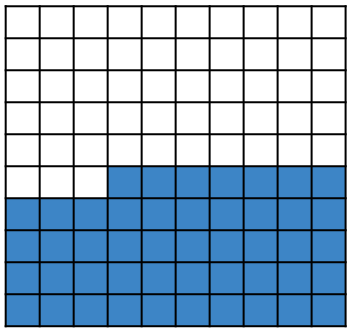

B. Zapiš příklad na sčítání (kostičky + kuličky = ...).

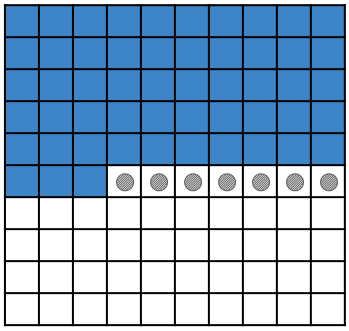

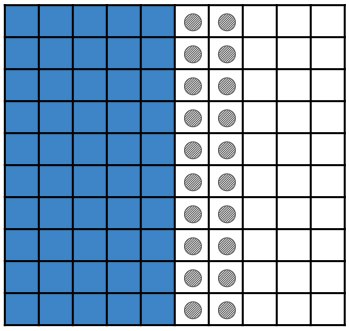

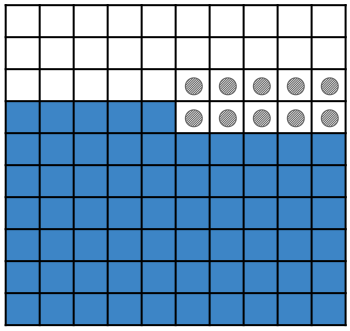

C. Zakresli příklad na sčítání pomocí dvou barev.

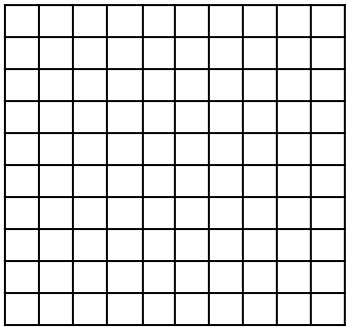

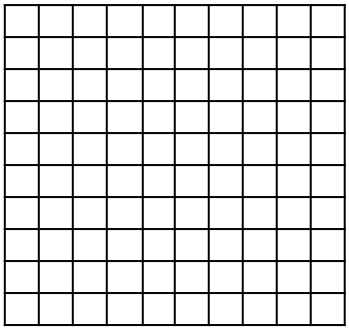

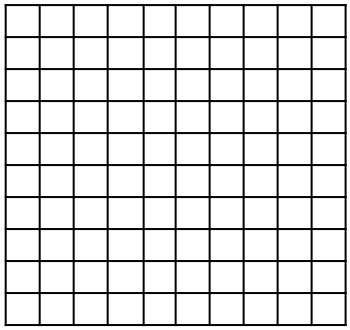

10 + 70 = ___

55 + 10 = ___

32 + 18 = ___